1.

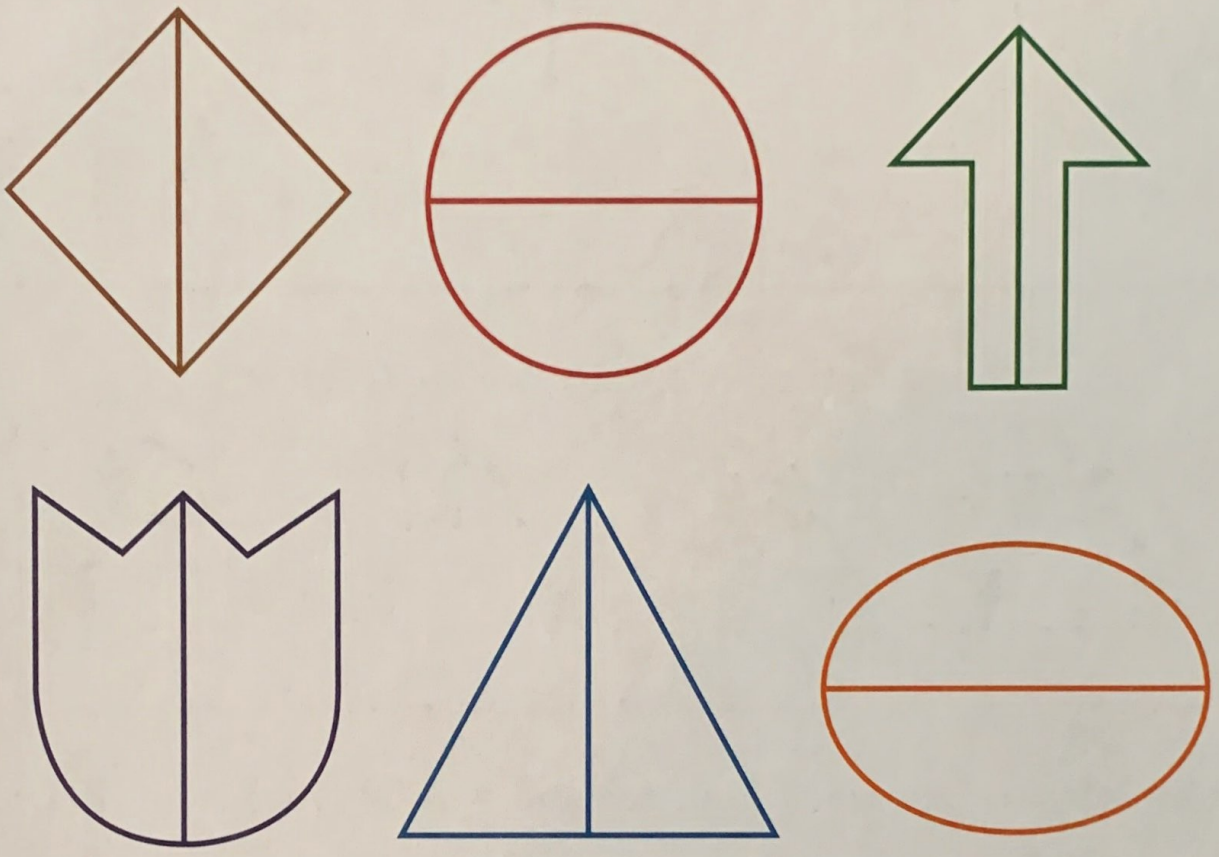

Color one half of each shape.

2.

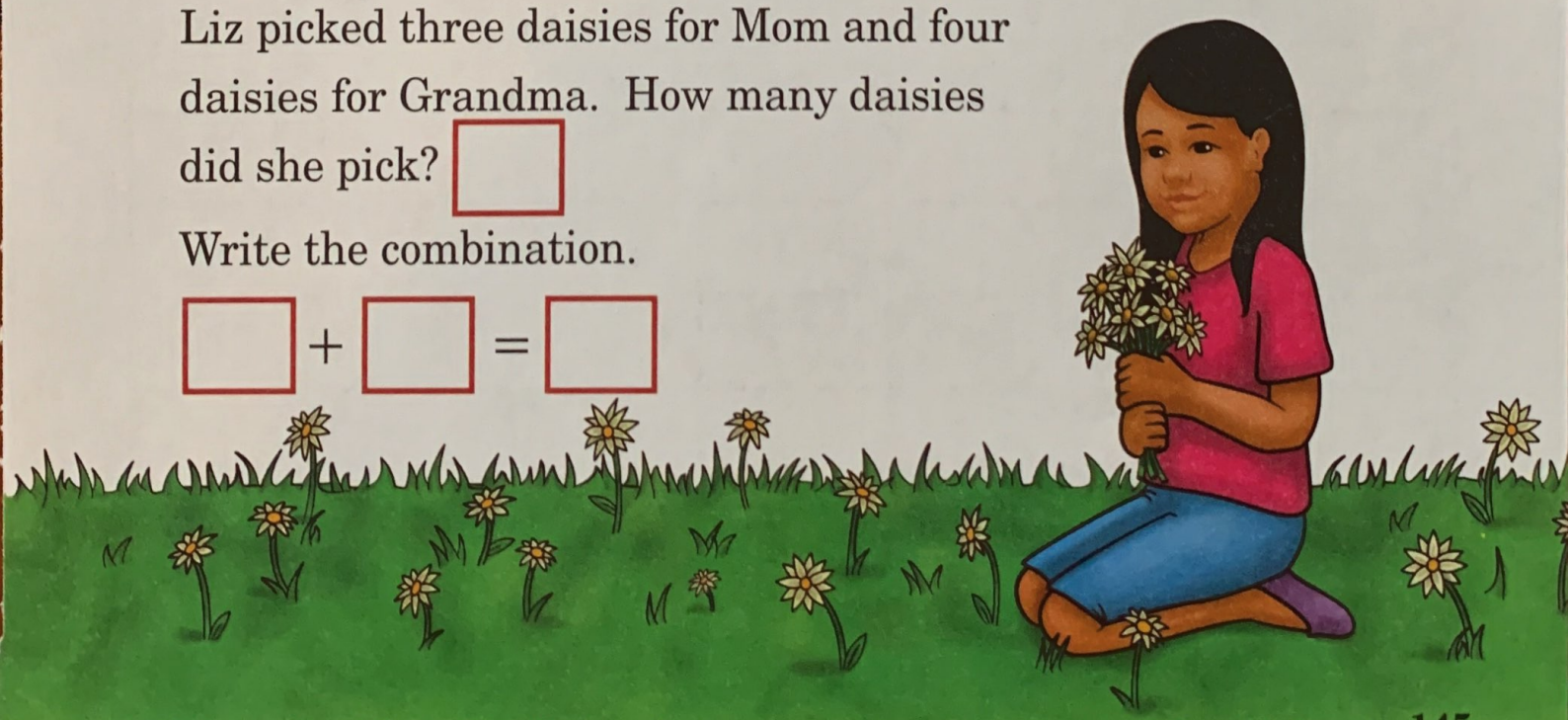

Listen as your teacher reads the story problem.

Liz picked three daisies for Mom and four daisies for Grandma. How many daisies did she pick? ☐

Write the combination.

☐ + ☐ = ☐

Copyright © mmxiii Pensacola Christian College • Not to be reproduced.